Test Title: enVisionmath2.0 - Grade 2 - End of Year

Student Name :

Date :

Copyright © Pearson Education, Inc.

Zelda planted 15 flowers.

Nico planted 23 flowers.

Kyla planted 31 flowers.

How many flowers did the three children plant altogether?

- A. 46
- B. 54
- C. 38
- D. 69

Copyright © Pearson Education, Inc.

Part A

Parker lines up his toy cars in 3 rows of 3 cars.

Which group of cars shows the array of Parker's toy cars?

A. 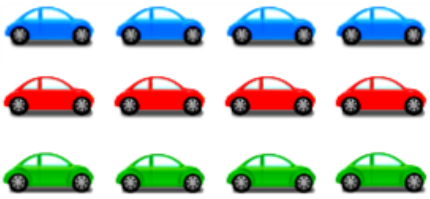

B. 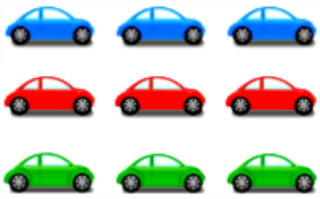

C. 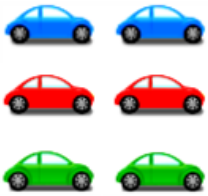

D. 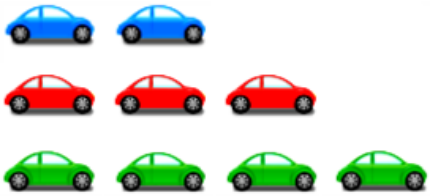

Part B

Which equation shows Parker's array of toy cars?

A. 4 + 4 + 4 = 12

B. 3 + 3 = 6

C. 3 + 3 + 3 = 9

D. 3 + 3 + 3 + 3 = 12

Copyright © Pearson Education, Inc.

Part A

Which model shows how to make a 10 to find 16 – 8?

A.

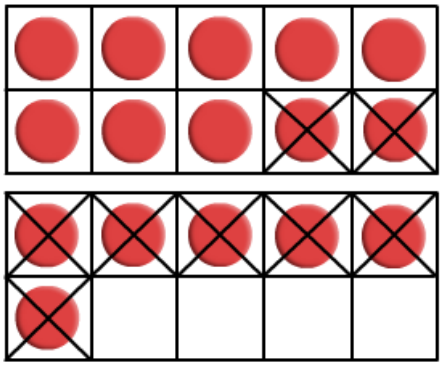

B.

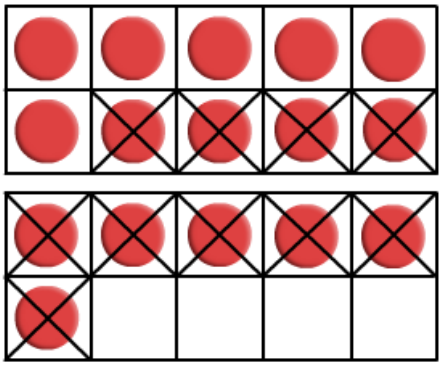

C.

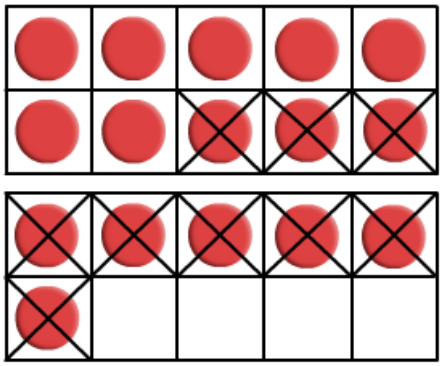

D.

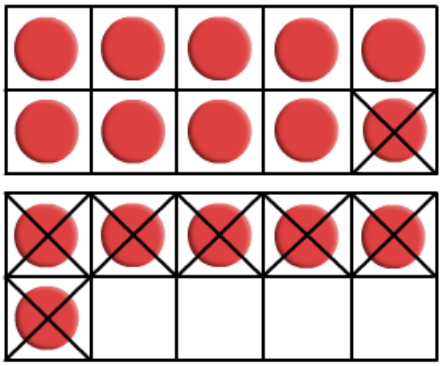

Part B

Complete the equation.

Enter your answer in the box.

16 – 8 = _____

Copyright © Pearson Education, Inc.

Which is equal to 26 + 47?
Choose all that apply.

- ☐ A. 60 + 13
- ☐ B. 50 + 33
- ☐ C. 73
- ☐ D. 20 + 40 + 6 + 7

Copyright © Pearson Education, Inc.

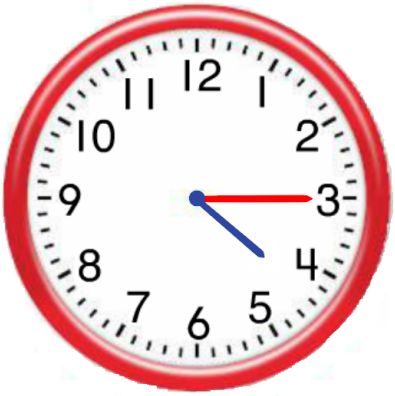

The clock shows the time that Addie leaves to take her grandma cookies.
It takes her 15 minutes to walk to her grandma's house.
At what time will Addie arrive at her grandma's house?

Choose all that apply.

- [ ] A. quarter past 4
- [ ] B. half past 4
- [ ] C. 15 minutes after 4
- [ ] D. 15 minutes before 4

Copyright © Pearson Education, Inc.

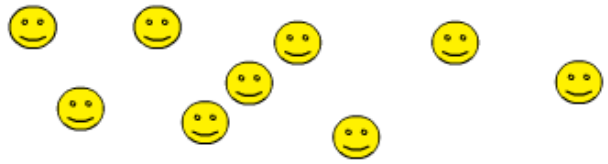

Lamar drew 9 smiley faces.

Part A

Which shows how Lamar can arrange the smiley faces in an array?

A. 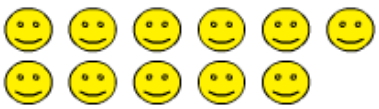

B. 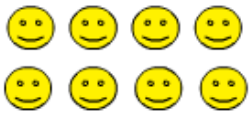

C. 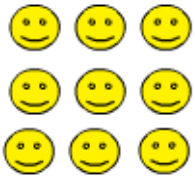

D. 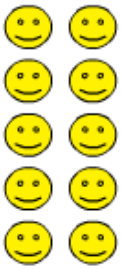

Part B

How can you tell if 9 is an even or odd number? Complete the explanation.

When I make pairs, there is Choose.. left over, so 9 is an Choose.. number.

Darcy needs 58 tomato plants for the garden.
She already has 36 tomato plants.
Eddie gives her 14 more tomato plants.
How many more tomato plants does Darcy need?

Part A

Which equations are used to solve the problem?

- A. 36 + 14 = 50
  58 – 50 = 8
- B. 58 + 14 = 72
  72 – 36 = 36
- C. 58 + 36 = 94
  94 – 14 = 80
- D. 36 + 14 = 50
  50 + 58 = 108

Part B

Solve the problem. Enter your answer in the box.

Darcy needs _____ more tomato plants.

Copyright © Pearson Education, Inc.

Use the frame to help you solve the problem.

Macy has 42 stickers.
She puts 17 stickers on a pencil box.
How many stickers are NOT on the pencil box?

	Tens	Ones
	☐	☐
	4	2
−	1	7

- A. 35
- B. 25
- C. 59
- D. 39

Copyright © Pearson Education, Inc.

Which is the value of the 9 in the number 956?

A. 9 ones

B. 9 tens

C. 9 hundreds

D. 95 tens

Copyright © Pearson Education, Inc.

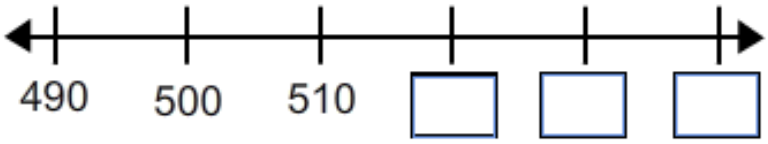

Skip count on the number line.

Drag the numbers into the correct boxes.

Numbers may be used once, more than once, or not at all.

511 520 530 540 515

Mandy has a box full of buttons. She takes out 100 buttons from the box. Now there are 449 buttons in the box.

How many buttons were in the box before Mandy took 100 of them out?

- A. 649
- B. 349
- C. 549
- D. 459

Copyright © Pearson Education, Inc.

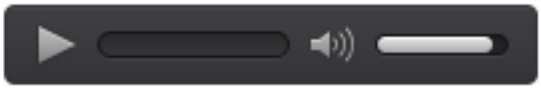

Is the difference equal to 281?

Choose Yes or No.

Use different strategies to subtract.

500 – 219	Choose..
562 – 281	Choose..
719 – 430	Choose..
381 – 100	Choose..

Copyright © Pearson Education, Inc.

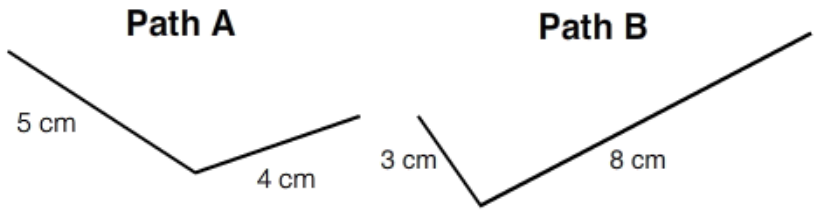

Use the paths to answer the questions.

Part A

Find the length of each path. Enter your answers in the boxes.

Path A: _____ cm

Path B: _____ cm

Part B

Which path is longer? How much longer?

- A. Path A; 1 centimeter longer
- B. Path A; 2 centimeters longer
- C. Path B; 2 centimeters longer
- D. Path B; 3 centimeters longer

There are 42 ducks on the pond.
14 ducks fly away.
How many ducks are left?

Part A

Daniel breaks apart 14 as 12 + 2. He knows that 42 – 12 = 30 and 30 + 2 = 32.
Daniel says there are 32 ducks left.

Do you agree or do not agree? Choose...

Part B

Which explains why you agree or do not agree with Daniel's strategy?

A. Daniel added 2 to 30 to get the correct answer. 30 + 2 = 32, so 32 ducks are left.

B. Daniel should have subtracted 32 from 40 to get the correct answer. 40 – 32 = 8, so 8 ducks are left.

C. Daniel should have subtracted 2 from 30 to get the correct answer. 30 – 2 = 28, so 28 ducks are left.

D. Daniel should have added 14 to 30 to get the correct answer. 30 + 14 = 44, so 44 ducks are left.

Copyright © Pearson Education, Inc.

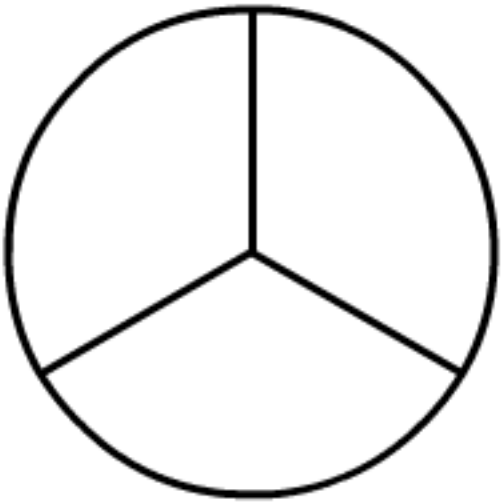

This circle is divided into three equal parts.

Which words can you use to correctly describe the whole circle?

A. two equal shares

B. three thirds

C. two halves

D. one third

Copyright © Pearson Education, Inc.

Is the statement true?

Choose Yes or No.

814 < 841	Choose..
589 = 598	Choose..
431 < 413	Choose..
347 < 348	Choose..

Copyright © Pearson Education, Inc.

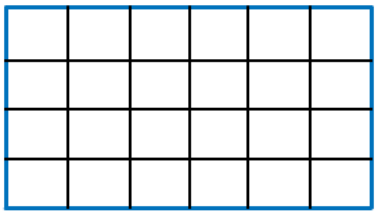

Count the number of squares in the rows and columns of the rectangle.

Part A

Add by rows to find how many squares are in the rectangle.

Drag the numbers to complete the equation.
Numbers may be used once, more than once, or not at all.

4 6 20 5 24

Rows: ☐ + ☐ + ☐ + ☐ = ☐ squares

Part B

Add by columns to find how many squares are in the rectangle.

Drag the numbers to complete the equation.
Numbers may be used once, more than once, or not at all.

6 24 5 20 4

Columns: ☐ + ☐ + ☐ + ☐ + ☐ + ☐ = ☐ squares

On Saturday, Eli caught 7 fish, Grace caught 3 fish, Cam caught 6 fish, and Becca caught 10 fish.

Part A

Which bar graph shows these data?

A.

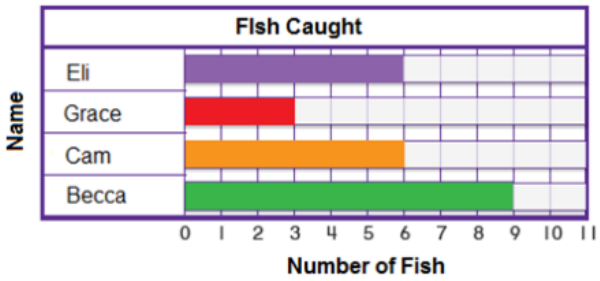

B.

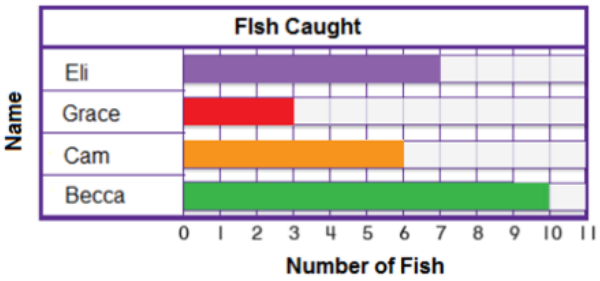

C.

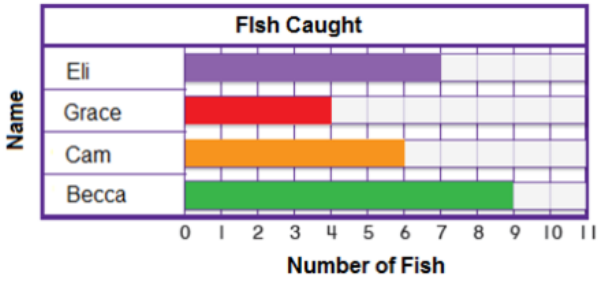

D.

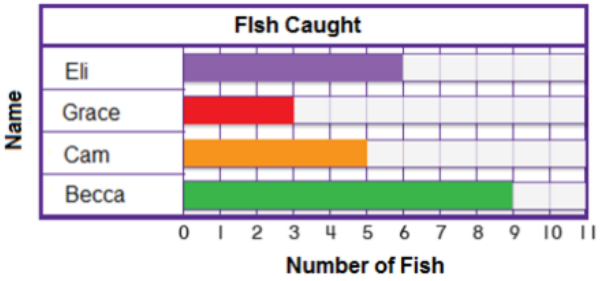

Part B

How many more fish did Becca catch than Eli?

Enter your answer in the box.

_____ more fish

Copyright © Pearson Education, Inc.

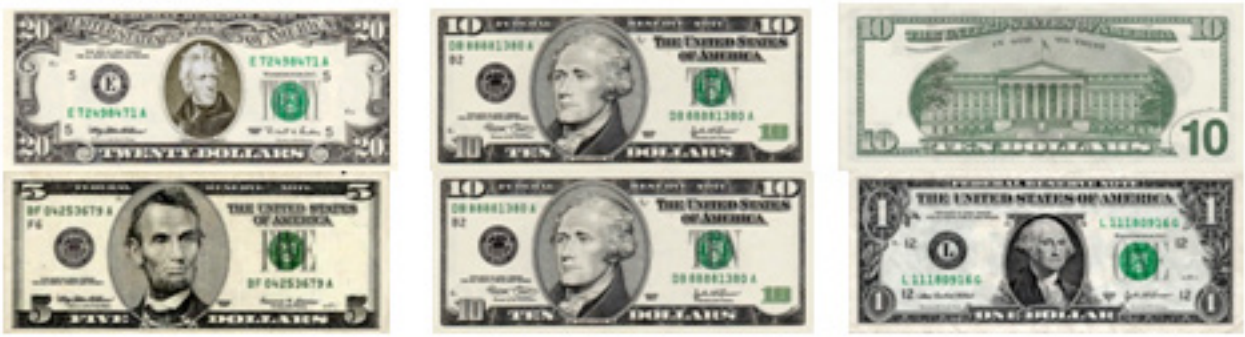

Ms. Carter has the dollar bills shown here.

How many dollars does Ms. Carter have?

- A. $55
- B. $47
- C. $56
- D. $52

Copyright © Pearson Education, Inc.

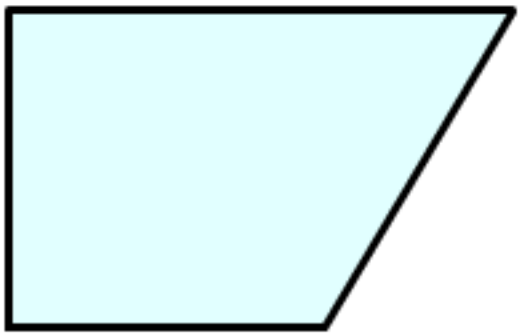

Andre draws a polygon.

Does each statement describe Andre's polygon?
Choose Yes or No.

Andre's polygon has two right angles.	Choose..
Andre's polygon has 4 right angles.	Choose..
Andre's polygon has 4 sides.	Choose..
Andre's polygon is a quadrilateral.	Choose..

Copyright © Pearson Education, Inc.

Carla has a piece of yarn that is 67 centimeters long.
She measures and cuts off 26 centimeters.
How much yarn is left?

Part A

Which tools can you use to solve the problem?
Choose all that apply.

- ☐ A. number line
- ☐ B. paper and pencil
- ☐ C. centimeter ruler
- ☐ D. yard stick

Part B

Drag tiles to show the equation with a ? for the unknown in the problem.
Numbers may be used once or not at all.

67 51 93 ? 26

[ ] – [ ] = [ ]

Part C

Solve the problem. How much yarn is left?

Enter your answer in the box.

[ ] centimeters

Copyright © Pearson Education, Inc.